Identifying Parts of a Parabola Worksheet

For each of the following parabolas, identify the following properties:

Parabola Graph	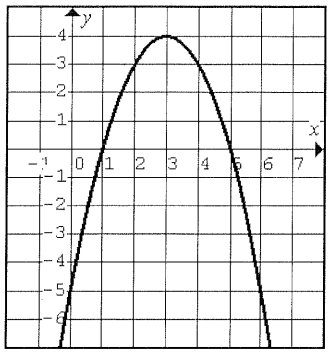	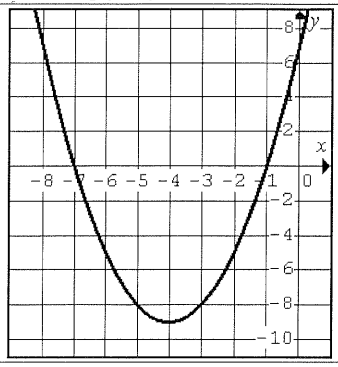	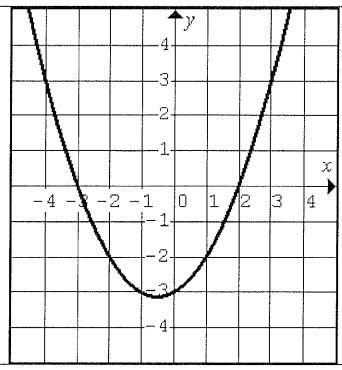
Vertex			
Max/min value			
Axis of Symmetry			
Zero(s)			
Direction of Opening			
y-intercept			

Parabola Graph	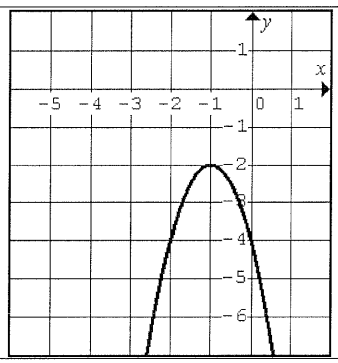	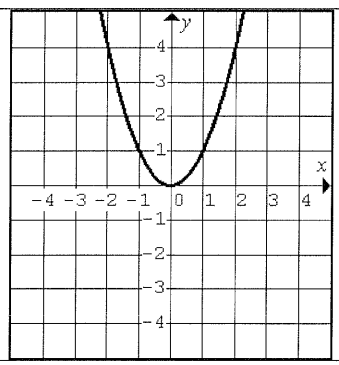	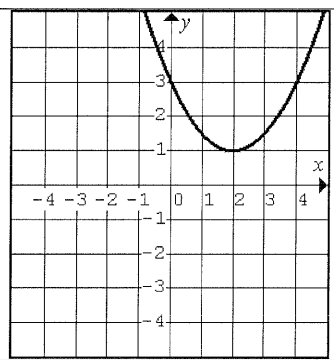
Vertex			
Max/min value			
Axis of Symmetry			
Zero(s)			
Direction of Opening			
y-intercept			